NAME _____ DATE _____

ATTRIBUTES OF GEOMETRY SHAPES

Describe two dimensional shapes based on attributes.

A)

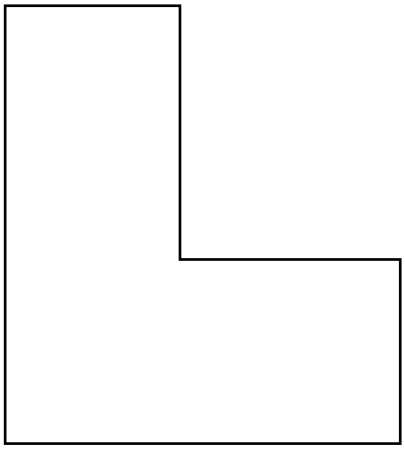

B)

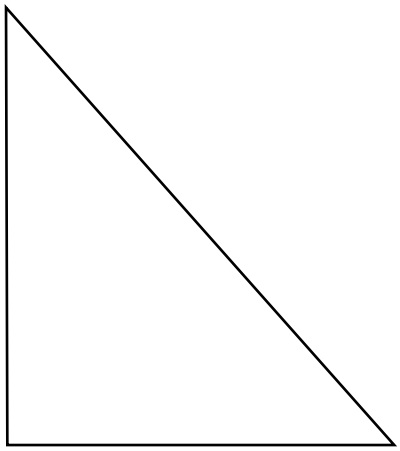

C)

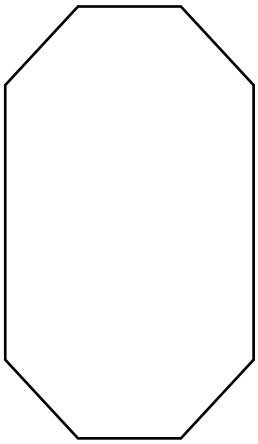

D)

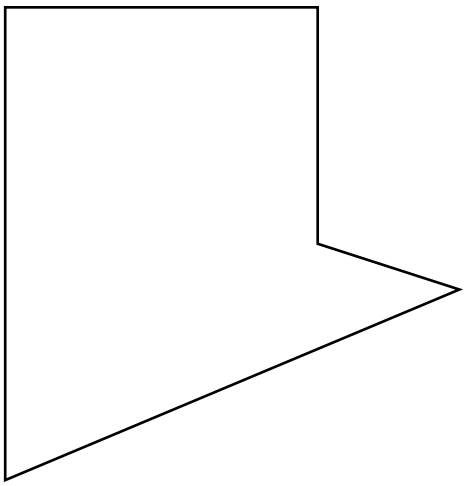

1) Which shape have the most sides? ___.

2) Which shape have 3 fewer angles than shape ‘C’? ___.

3) What shape have 3 more sides than shape ‘B’? ___.

4) Which of these shapes have the same number of sides as angles? _____.

edubuzzkids.com © 2015. All Rights Reserved.